CERTKILL

The Open Group

Exam OG0-021

ArchiMate 2 Part 1 Examination

Version: 6.0

[Total Questions: 80]

https://certkill.com

Topic break down

Topic	No. of Questions
Topic 1: Volume A	40
Topic 2: Volume B	40

Topic 1, Volume A

Question No : 1 - (Topic 1)

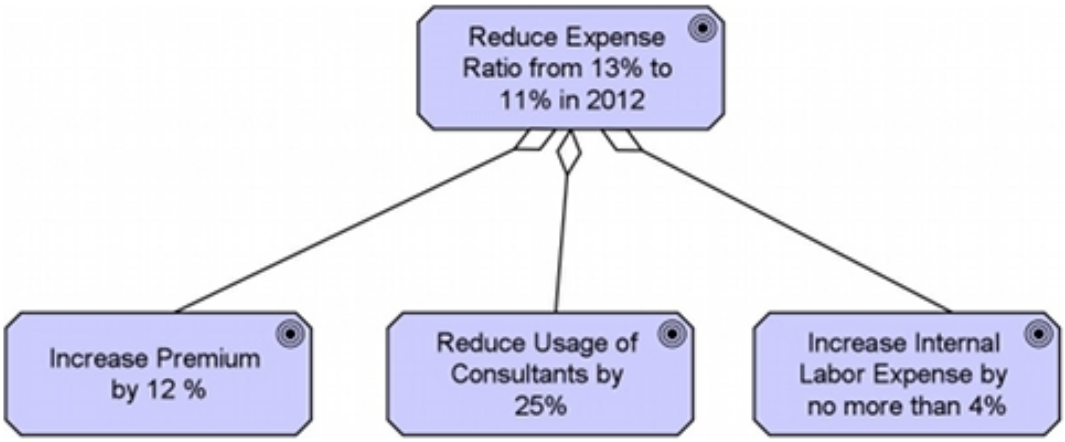

Consider the following diagram:

Which answer most accurately interprets what the diagram indicates about the goal "Reduce Expense Ratio from 13% to 11% in 2012"?

A. The goal is decomposed into three other goals
B. The goal is similar to the three other goals
C. The goal must be achieved before any of the other three goals is achieved
D. The goal will be achieved if at least one of the other three goals is achieved in 2012

Answer: A

Question No : 2 - (Topic 1)

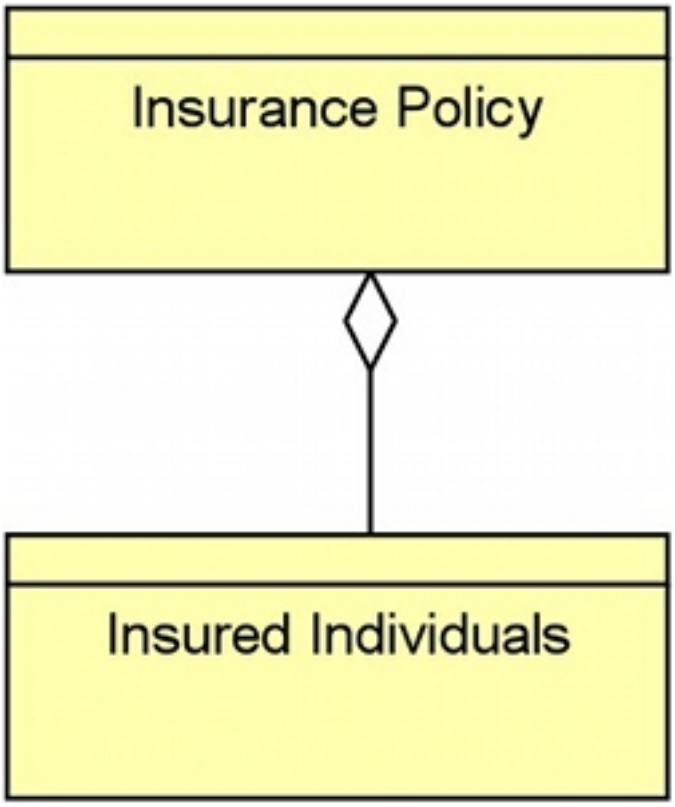

Consider the following diagram, which shows a relationship between two business objects:

Which of the following best describes the relationship shown in the diagram between Insurance Policy and Insured Individuals?

A. Insurance policy is composed of insured individuals
B. Insurance policy is used by insured individuals
C. All required information about insured individuals is stored within the insurance policy record
D. Insurance policy groups insured individuals

Answer: D

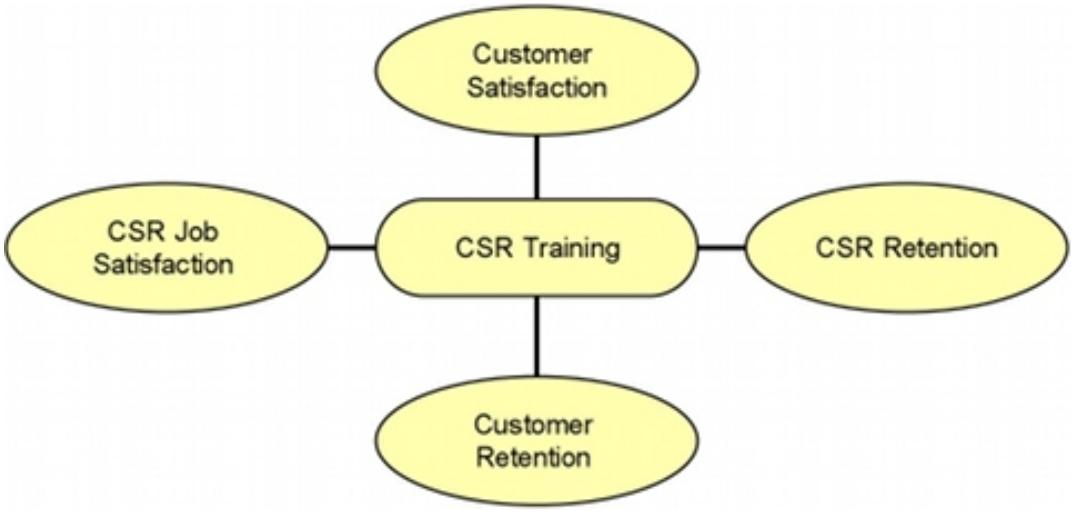

Question No : 3 - (Topic 1)

Consider the following diagram, in which CSR stands for Customer Service Representative:

Which of the following statements is expressed by the diagram?

A. CSR Training has four key modules, each focusing on a different topic
B. The CSR Training business service is valuable in four different ways
C. CSR Training is a basic service, upon which four sub-services depend
D. CSR Training accesses four different types of information

Answer: B

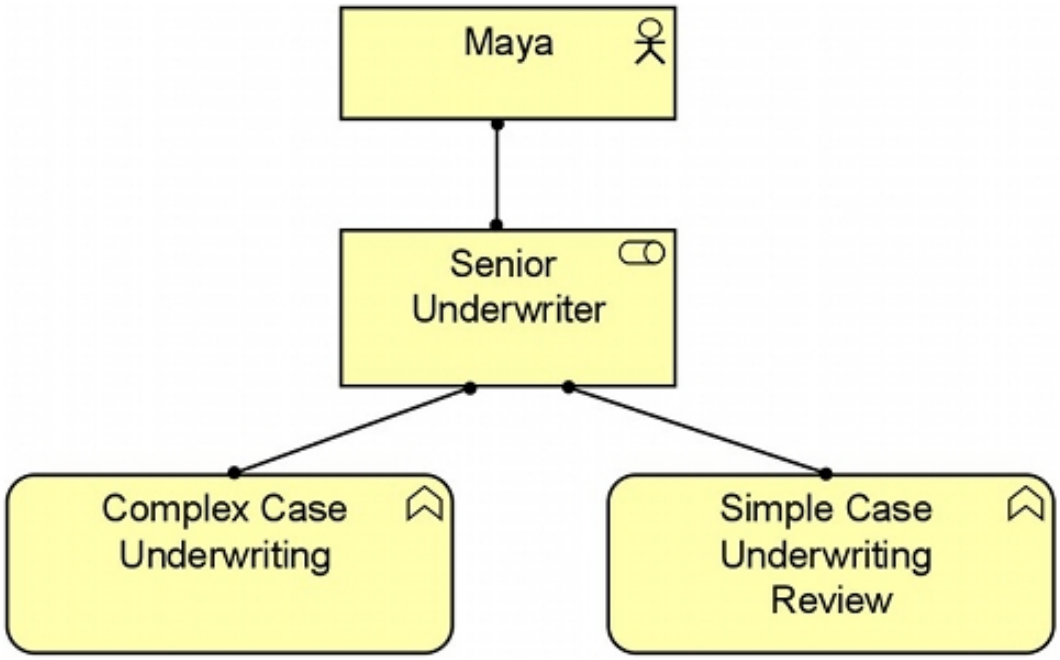

Question No : 4 - (Topic 1)

Maya has been working for ArchiSurance for five years. The following diagram describes her responsibilities:

Which of the following answers best interprets the diagram?

A. Maya works with the Senior Underwriter who works directly on complex cases and reviews simple cases
B. Maya supervises a Senior Underwriter who works directly on complex cases and reviews simple cases
C. In her Senior Underwriter role, Maya supervises separate teams that work directly on complex cases and review simple ones
D. In her Senior Underwriter role, Maya works directly on complex cases and reviews simple cases

Answer: D

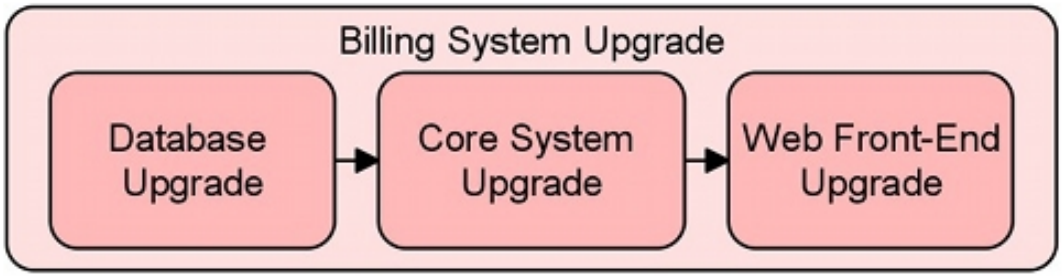

Question No : 5 - (Topic 1)

Consider the following diagram using the Implementation and Migration extension:

Which of the following statements correctly describes the concepts shown in the diagram?

A. Business processes
B. Plateau and deliverables
C. Project components
D. Work packages

Answer: D

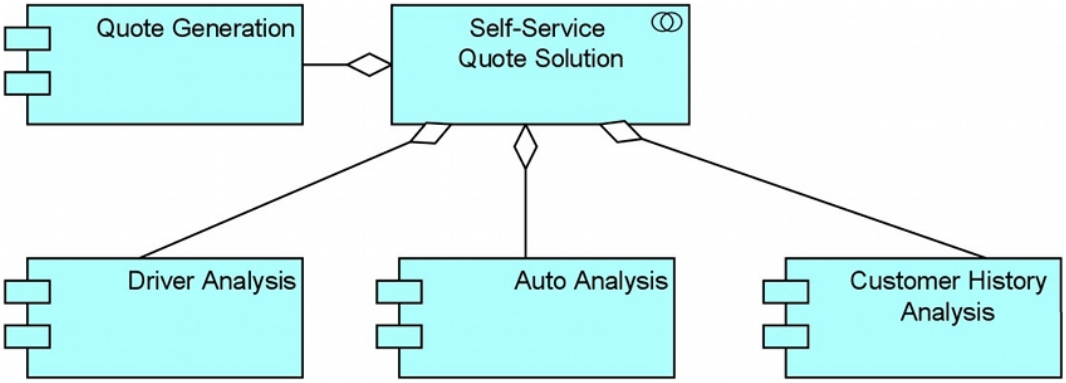

Question No : 6 - (Topic 1)

Consider the following diagram representing part of a key PRO-FIT capability: self-service online price quotes for its auto insurance customers:

Which of the following answers best interprets this diagram?

A. The Self-Service Quote Solution is an application service that uses four separate application components
B. The Self-Service Quote Solution is an application collaboration that includes four application components that work together
C. The Self-Service Quote Solution is an application component that accesses four different types of data objects
D. The Self-Service Quote Solution is an application component that collaborates with four service modules

Answer: B

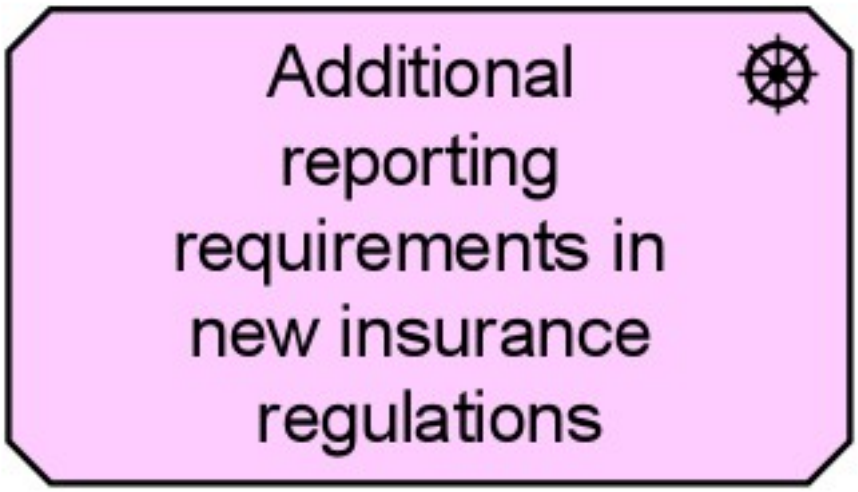

Question No : 7 - (Topic 1)

Consider the following symbol, which represents information about a transformation project at ArchiSurance involving systems and business processes:

Which of the following statements correctly expresses the meaning of the symbol?

A. The ArchiSurance legal department has determined the impact of the new regulations
B. The project must satisfy requirements for additional reporting
C. The additional reporting requirements in new insurance regulations are driving change at ArchiSurance
D. The project's systems must be flexible enough to accommodate any future changes in reporting requirements

Answer: C

Question No : 8 - (Topic 1)

Which of the following best describes why ArchiMate supports specialization of concepts?

A. It is the only way to model enterprise architecures that are useable and easy to communicate to the stakeholders
B. It is needed to represent the same concept on different viewpoints
C. It provides extra flexibility, enabling users to customize the language to their own preferences and needs, while maintaining the underlying precise definition of the concepts
D. It is allowed because without this mechanism it would be impossible to add attributes to ArchiMate concepts and relations

Answer: C

Question No : 9 - (Topic 1)

Which application layer concept is defined as a passive element?

A. Application component
B. Application function r
C. Data object
D. Business object

Answer: C

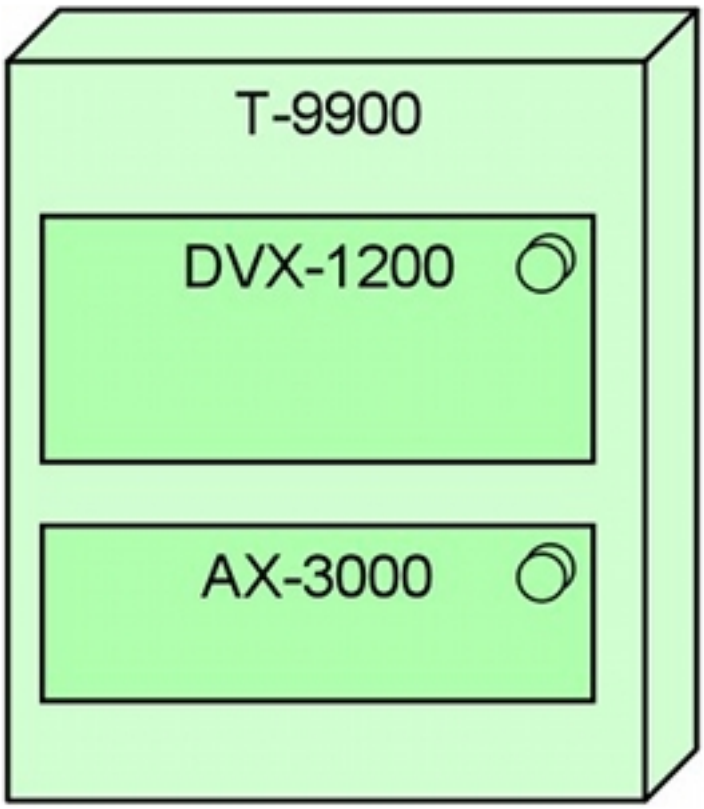

Question No : 10 - (Topic 1)

The diagram below shows key elements of the configuration of ArchiSurance's newest and most powerful high-end server, which is a model T-9900:

Which of the following descriptions of the configuration is most consistent with the diagram?

A. The T-9900 is fitted with a DVX-1200 cooling system and and AX-3000 onboard disk

array
B. The T-9900 is running PRO-FIT's custom, internally-developed DVX-1200 software for enterprise risk analysis and is fitted with an AX-3000 onboard disk array
C. The T-9900 node is running DVX-1200 middleware and the AX-3000 operating system software
D. The T-9900 is an assembly of DVX-1200 processing units and AX-3000 high-speed memory arrays

Answer: C

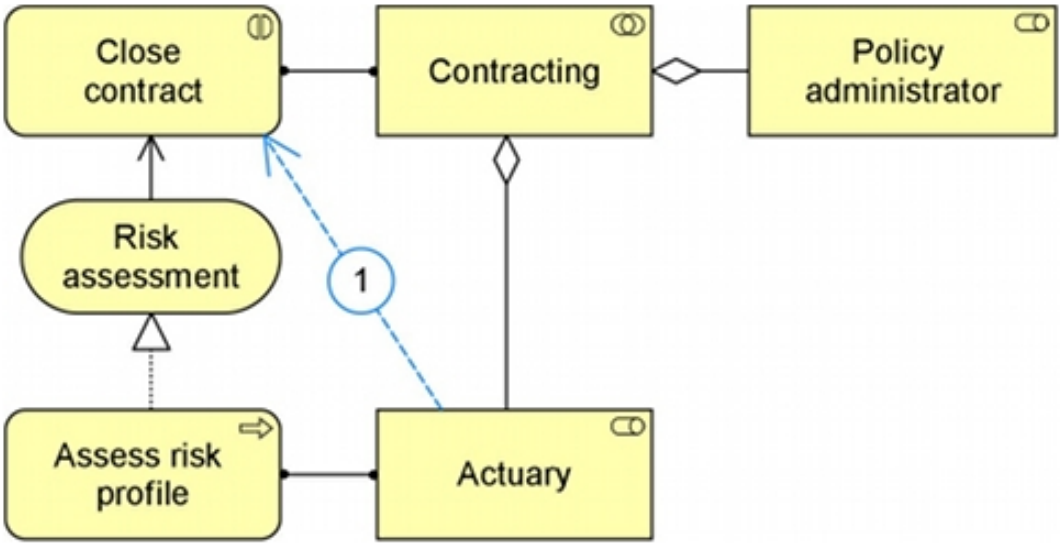

Question No : 11 - (Topic 1)

Consider the following diagram:

What is the strongest structural relationship that can be derived from business role Actuary to business interaction Close contract (indicated by number 1 in the diagram)?

A. Assignment
B. Aggregation
C. Realization
D. Used by

Answer: D

Question No : 12 - (Topic 1)