CERTKILL

The Open Group

Exam OG0-023

ArchiMate 2 Combined Part 1 and 2 Examination

Version: 7.0

[Total Questions: 103]

https://certkill.com

Topic break down

Topic	No. of Questions
Topic 1: Part 1 Questions	87
Topic 2: Part 2 Scenarios	16

Topic 1, Part 1 Questions

Question No : 1 - (Topic 1)

Which of the following answers contain only concepts within the scope of the ArchiMate Motivation extension?

A. Principle, Requirement, Work Package
B. Business Object, Business Process, Assessment
C. Program, Project, Plateau
D. Stakeholder, Driver, Principle

Answer: D

Question No : 2 - (Topic 1)

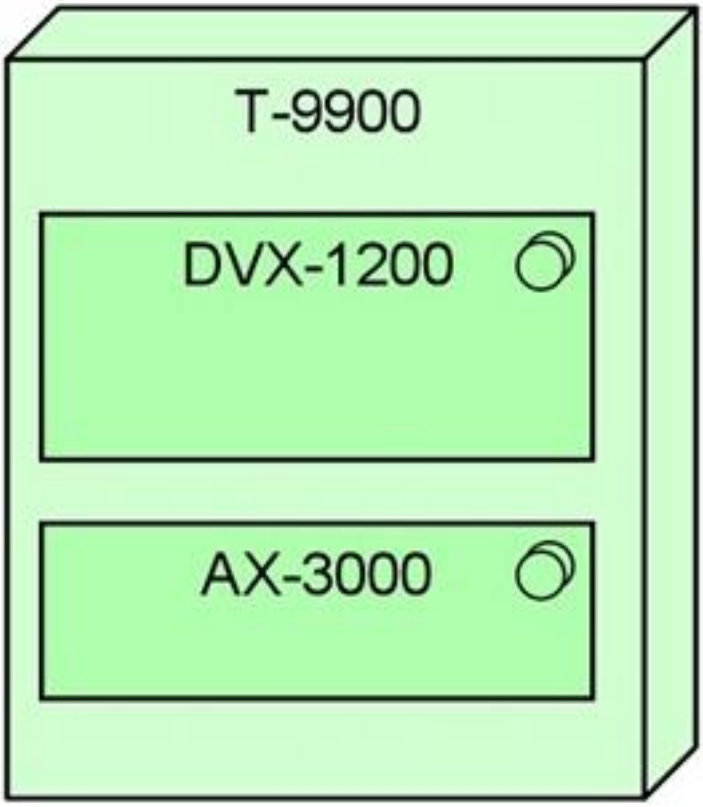

The diagram below shows key elements of the configuration of ArchiSurance's newest and most powerful high-end server, which is a model T-9900:

Which of the following descriptions of the configuration is most consistent with the

diagram?

A. The T-9900 is fitted with a DVX-1200 cooling system and AX-3000 onboard disk array
B. The T-9900 is running PRO-FIT's custom, internally-developed DVX-1200 software for enterprise risk analysis and is fitted with an AX-3000 onboard disk array
C. The T-9900 node is running DVX-1200 middleware and the AX-3000 operating system software
D. The T-9900 is an assembly of DVX-1200 processing units and AX-3000 high-speed memory arrays

Answer: C

Question No : 3 - (Topic 1)

Which of the following best defines “architecture” in the context of the ArchiMate standard?

A. A high-level summary of a system that is accessible to non-technical executives and other stakeholders
B. A formal description of a system, or a detailed plan of the system at component level to guide its implementation
C. A description of each component of a system in sufficient detail to ensure that the component is designed and built correctly in every respect
D. An enumeration of the key concepts and philosophies that motivate and shape a major system

Answer: B

Question No : 4 - (Topic 1)

Which two concepts from the generic ArchiMate metamodel represent the external view on a system?

A. Services and components
B. Service and interface
C. An active structure element and interface
D. A behavior element and interface

Answer: B

Question No : 5 - (Topic 1)

What is the generic name in the ArchiMate language for the concept of an object on which behavior is performed?

A. Passive structure element
B. Data object
C. Active structure element
D. Passive data object

Answer: A

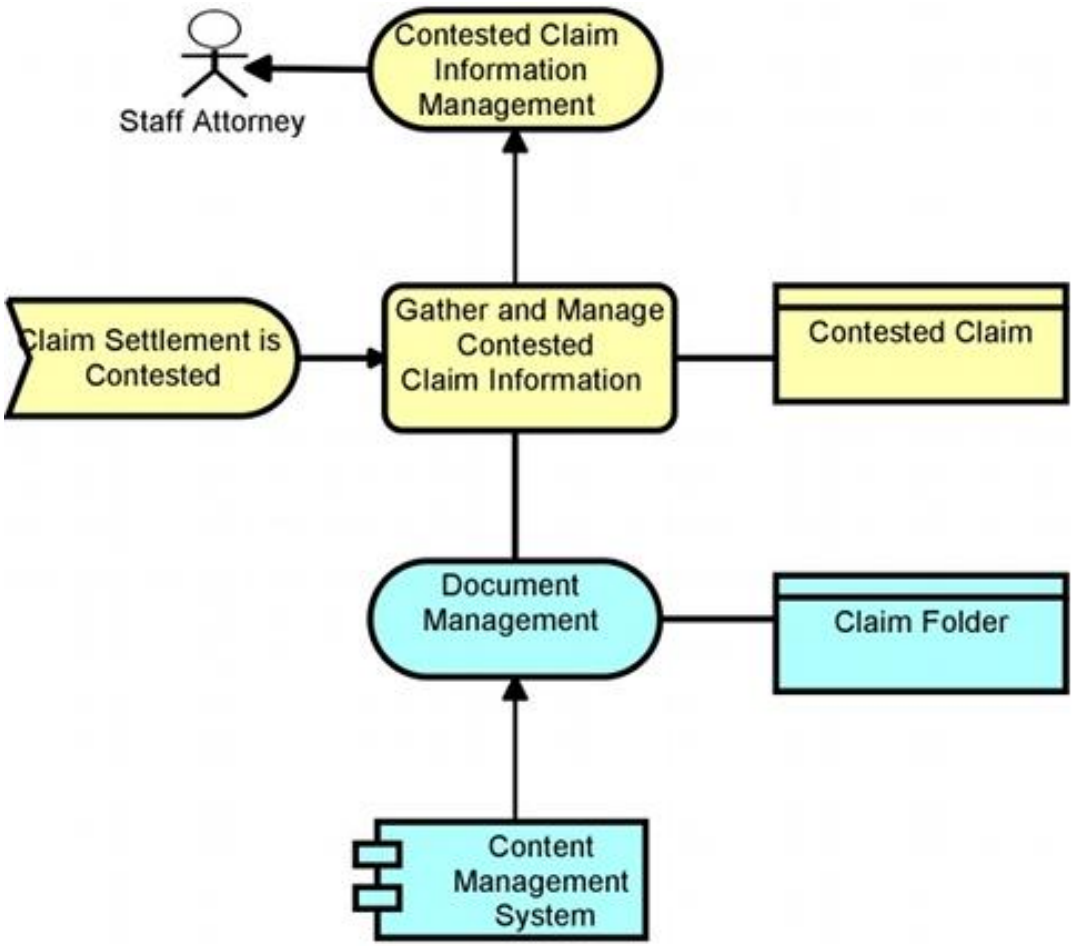

Question No : 6 - (Topic 1)

Consider the following diagram, which conforms to a standard ArchiMate viewpoint that uses a simplified notation:

To which standard ArchiMate viewpoint does this diagram conform?

A. Elementary viewpoint
B. Introductory viewpoint
C. Coherence viewpoint
D. Deciding viewpoint

Answer: B

Question No : 7 - (Topic 1)

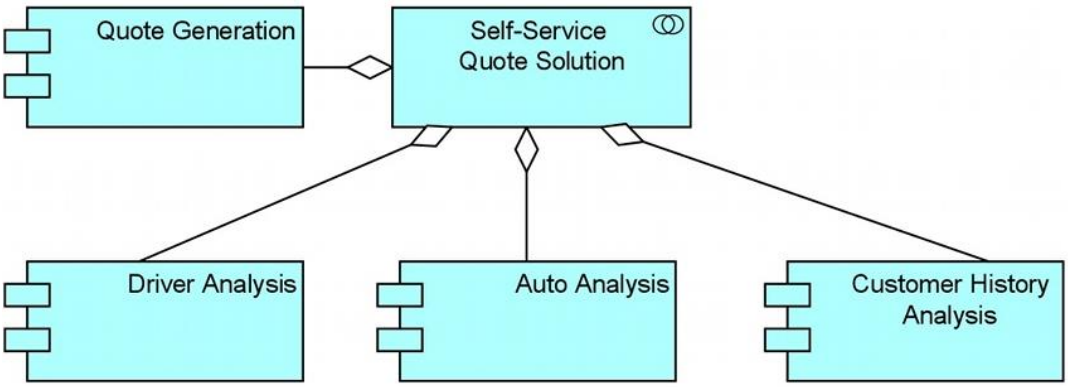

Consider the following diagram representing part of a key PRO-FIT capability: self-service online price quotes for its auto insurance customers:

Which of the following answers best interprets this diagram?

A. The Self-Service Quote Solution is an application service that uses four separate application components
B. The Self-Service Quote Solution is an application collaboration that includes four application components that work together
C. The Self-Service Quote Solution is an application component that accesses four different types of data objects
D. The Self-Service Quote Solution is an application component that collaborates with four service modules

Answer: B

Question No : 8 - (Topic 1)

Which concept from the Motivation extension is most appropriate to represent any or all of the results of a SWOT (strengths, weaknesses, opportunities, threats) analysis?

A. Assessment
B. Driver
C. Requirement
D. Goal

Answer: A

Question No : 9 - (Topic 1)

Which of the following phases of the TOGAF ADM correspond most closely to the ArchiMate Motivation Extension?

A. Preliminary, Architecture Vision, Requirements Management
B. Opportunities and Solutions, Migration Planning, Implementation Governance
C. Architecture Change Management
D. Business Architecture, Information Systems Architectures, Technology Architecture

Answer: A

Question No : 10 - (Topic 1)

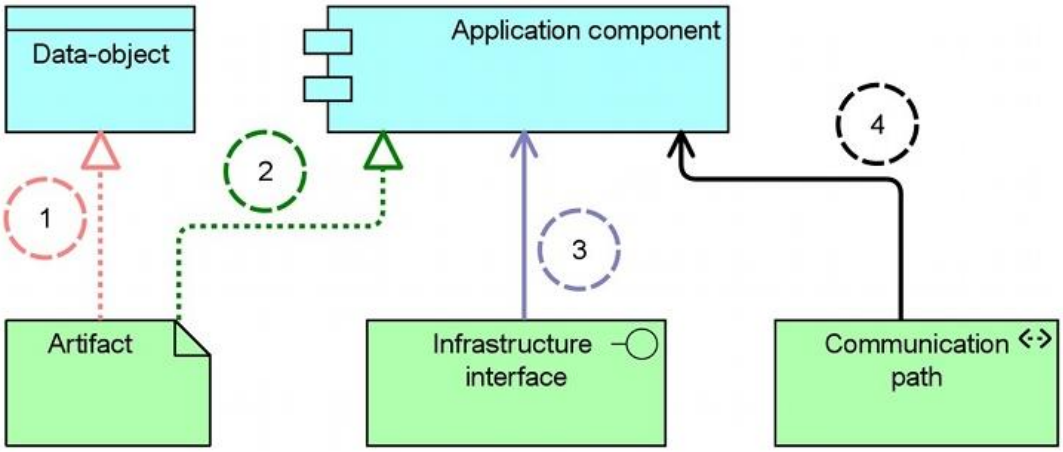

Consider the following diagram with four relationships modeled:

Which relationship modeled in the diagram is not allowed to connect the application layer with the technology layer?

A. Relationship 1

B. Relationship 2
C. Relationship 3
D. Relationship 4

Answer: D

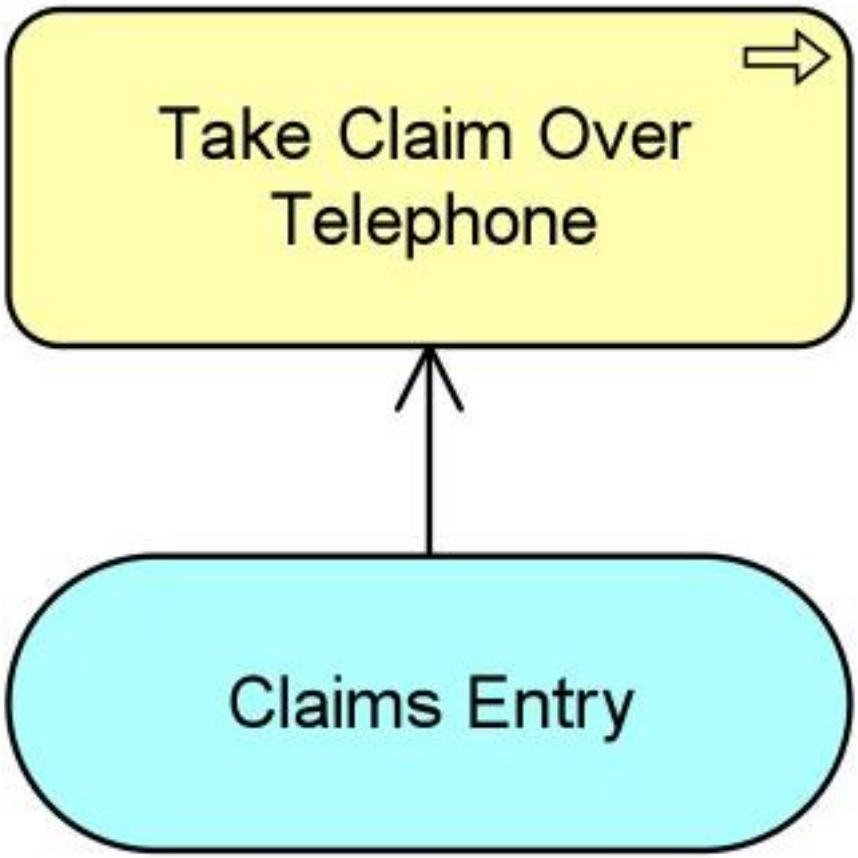

Question No : 11 - (Topic 1)

Consider the following diagram:

Which of the following answers best interprets the diagram?

A. The Claims Entry application service realizes the Take Claim Over Telephone business process
B. The Claims Entry application service is used by the Take Claim Over Telephone business process
C. Information flows from the Claims Entry application to the Take Claim Over Telephone business process
D. The Claims Entry business service is used by the Take Claim Over Telephone team

Answer: B

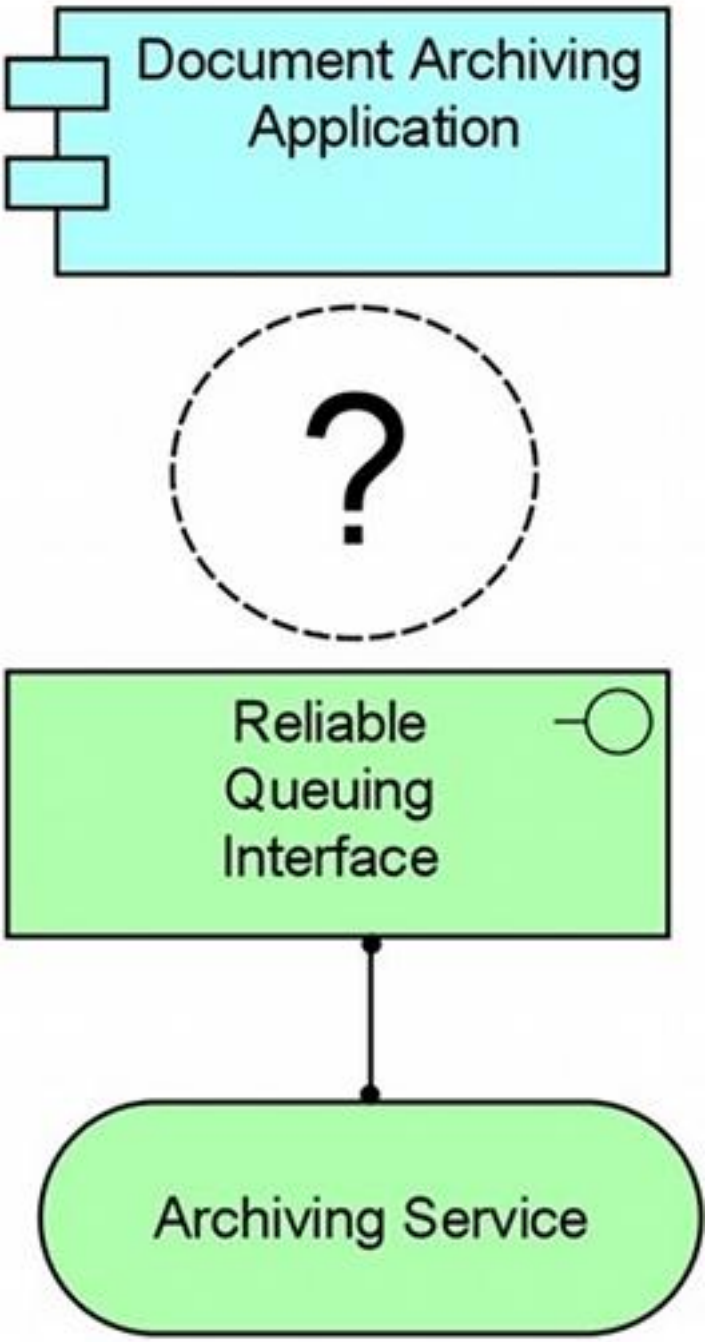

Question No : 12 - (Topic 1)

The Document Archiving application relies on an archiving service, which it accesses through a reliable queuing interface.

Which relationship would most accurately describe this situation?

A. Assignment
B. Realization
C. Used By
D. Triggering

Answer: C

Question No : 13 - (Topic 1)

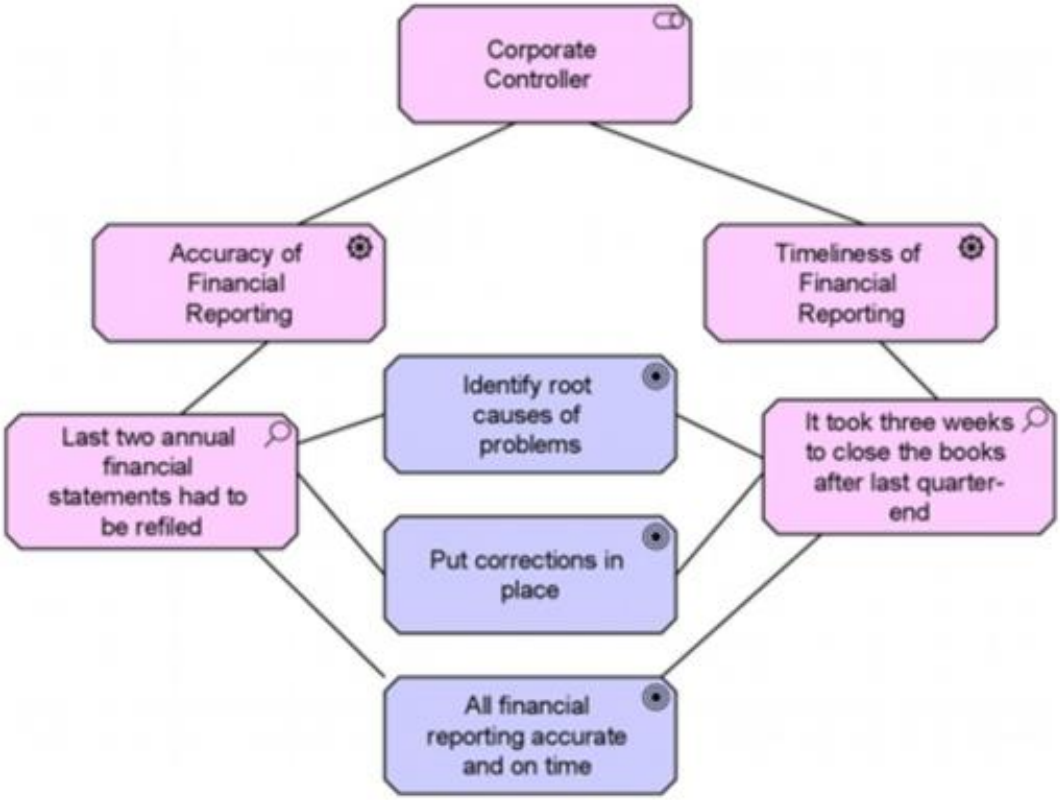

Consider the following example view:

Which of the following best describes how this view could be used?

A. To help infrastructure engineers design necessary increases in server capacity to improve the financial reporting
B. To assign software developers to the work packages needed to address problems with the financial reporting
C. To familiarize managers and enterprise architects with the motivations of the Corporate Controller
D. To put in place changes to business processes to address requirements of the Corporate Controller